NA12 Written strategies for addition

1 Add to find the totals.

	tens	ones
	5	4
+		4

	tens	ones
	3	2
+	5	3

	tens	ones
	1	7
+	4	1

	tens	ones
	6	4
+	2	1

	tens	ones
	2	5
+	3	3

	tens	ones
	4	0
+	4	5

2 Colour the 58 milkshakes pink. Colour the 85 milkshakes brown.

3

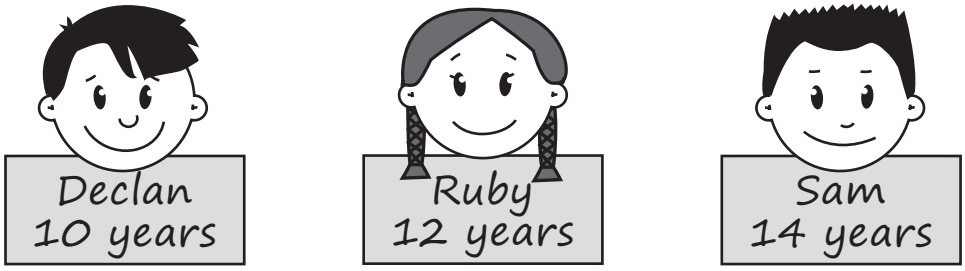

Here are three friends – Declan, Ruby and Sam.

How old will they each be in another 15 years?

+		+		+	

ISBN 978 1 74135 206 1

iMaths 1 Differentiation Tasks © Firefly Education Pty Ltd 2012

NA12 Written strategies for addition

1 Add to find the totals.

a

tens	ones
3	3
+	6

b

tens	ones
4	0
+ 3	9

c

tens	ones
6	2
+ 3	3

d

tens	ones
7	1
+ 1	7

e

5	1
+ 2	8

f

3	6
+ 4	2

g

9	3
+	4

h

4	0
1	5
+	4

2 Choose two items from the store to buy for each friend for Christmas.
Work out the total cost each time.

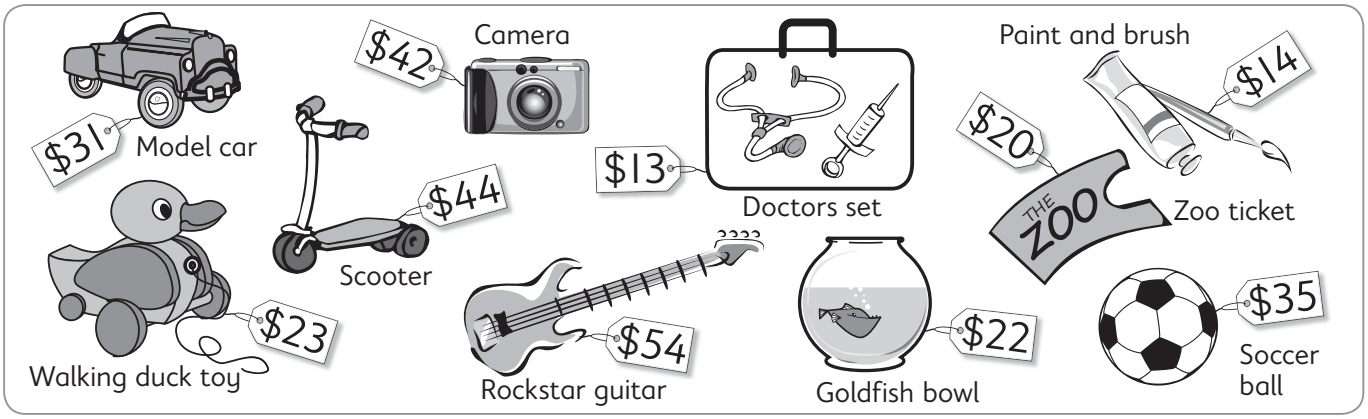

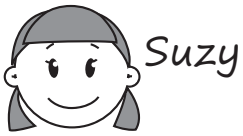
Suzy

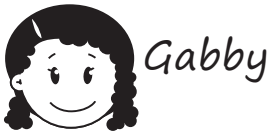
Gabby

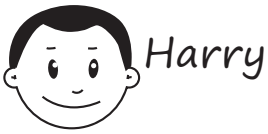
Harry

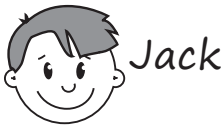
Jack

a

tens	ones
+	
$	

b

tens	ones
+	
$	

c

tens	ones
+	
$	

d

tens	ones
+	
$	

3 Use a calculator to find the total money you spent on your 4 friends. $

ISBN 978 1 74135 206 1
iMaths 1 Differentiation Tasks © Firefly Education Pty Ltd 2012

NA12 Written strategies for addition

1

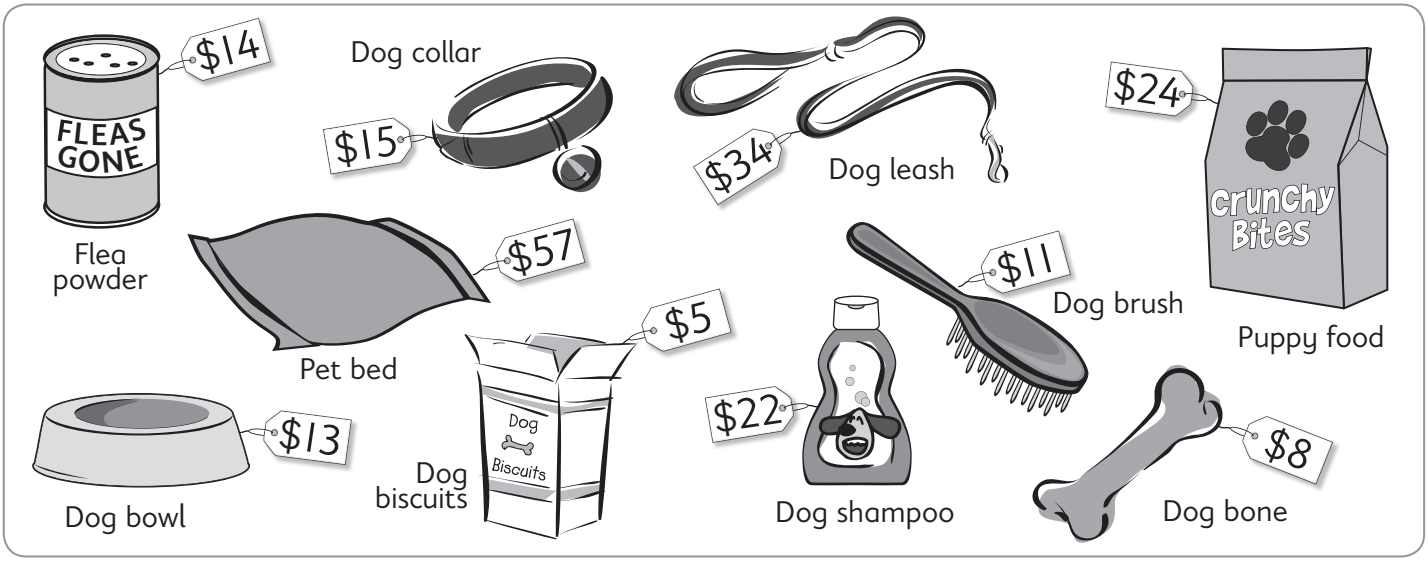

You've just adopted a puppy from the animal rescue center.
You will need to buy all the things a puppy needs.

2 dog bowls

\+

2 bags of puppy food

\+

pet bed

2 packs dog biscuits

\+

1 dog collar

1 dog leash

\+

1 dog bone

1 dog brush

\+

flea powder

dog shampoo

\+

2 Your friend Jack visited the pet store and spent $39 in total on two items. What could they have been?

\+ $39

\+ $39

ISBN 978 1 74135 206 1

iMaths 1 Differentiation Tasks © Firefly Education Pty Ltd 2012

NA12 Subtraction facts

1 Add to find the totals.

	tens	ones
	5	4
+		4
	5	8

	tens	ones
	3	2
+	5	3
	8	5

	tens	ones
	1	7
+	4	1
	5	8

	tens	ones
	6	4
+	2	1
	8	5

	tens	ones
	2	5
+	3	3
	5	8

	tens	ones
	4	0
+	4	5
	8	5

2 Colour the 58 milkshakes pink. Colour the 85 milkshakes brown.

TEACHER TO CHECK

3

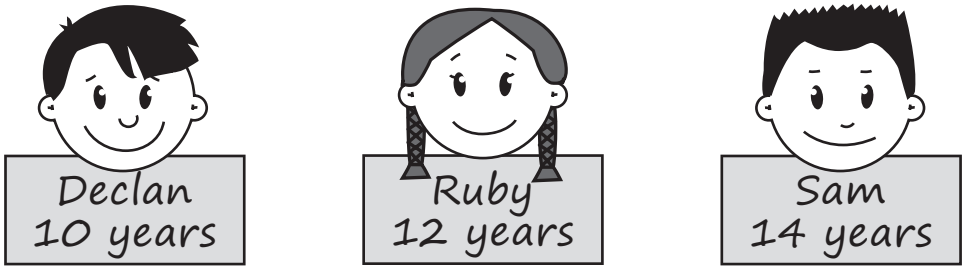

Here are three friends – Declan, Ruby and Sam.

How old will they each be in another 15 years?

	Declan	Ruby	Sam
	10	12	14
+	15	15	15
	25	27	29

ISBN 978 1 74135 207 8
iMaths 2 Differentiation Answers © Firefly Education Pty Ltd 2012

NA12 Subtraction facts

1 Add to find the totals.

a

	tens	ones
	3	3
+		6
	3	9

b

	tens	ones
	4	0
+	3	9
	7	9

c

	tens	ones
	6	2
+	3	3
	9	5

d

	tens	ones
	7	1
+	1	7
	8	8

e

	tens	ones
	5	1
+	2	8
	7	9

f

	tens	ones
	3	6
+	4	2
	7	8

g

	tens	ones
	9	3
+	+	4
	9	7

h

	tens	ones
	9	3
	1	5
+	+	4
	5	9

2 Choose two items from the store to buy for each friend for Christmas.
Work out the total cost each time.

TEACHER TO CHECK

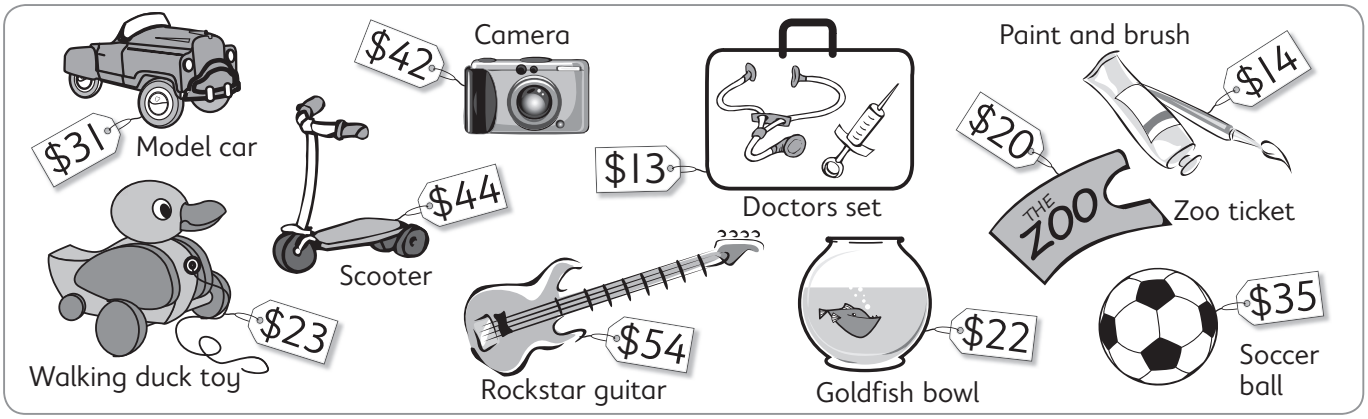

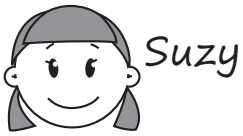
Suzy

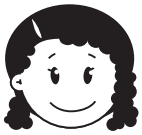
Gabby

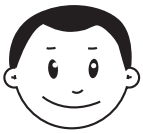
Harry

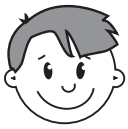
Jack

a

	tens	ones
+		
$		

b

	tens	ones
+		
$		

c

	tens	ones
+		
$		

d

	tens	ones
+		
$		

3 Use a calculator to find the total money you spent on your 4 friends. $ _____

TEACHER TO CHECK

ISBN 978 1 74135 207 8
iMaths 2 Differentiation Answers © Firefly Education Pty Ltd 2012

NA12 Subtraction facts

1

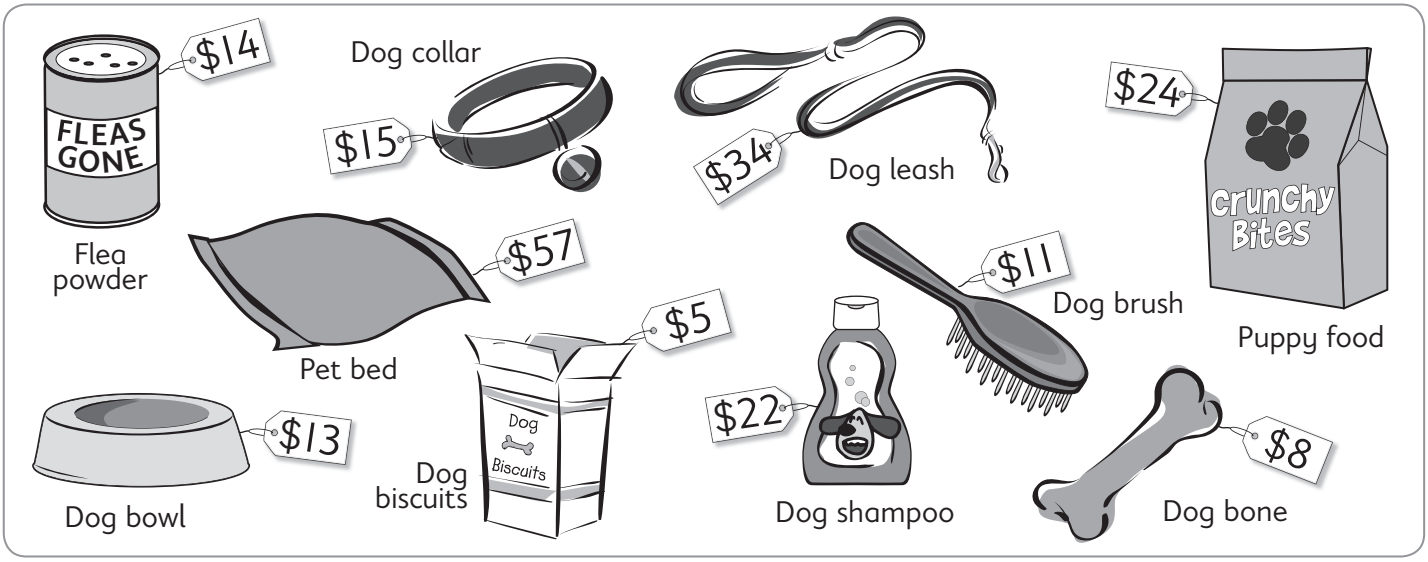

You've just adopted a puppy from the animal rescue center.
You will need to buy all the things a puppy needs.

2 dog bowls		13	2 bags of puppy food		24	pet bed		57
	+	13		+	24	2 packs dog biscuits	+	10
		26			48			67

1 dog collar		15	1 dog bone		8	flea powder		14
1 dog leash	+	34	1 dog brush	+	11	dog shampoo	+	22
		49			19			36

2 Your friend Jack visited the pet store and spent $39 in total on two items. What could they have been?

dog leash		34	puppy food		24
dog biscuits	+	5	dog collar	+	15
		$39			$39

ISBN 978 1 74135 207 8
iMaths 2 Differentiation Answers © Firefly Education Pty Ltd 2012